# Unit 16 Angles

Date: _____

## Practice 1 Understanding angles

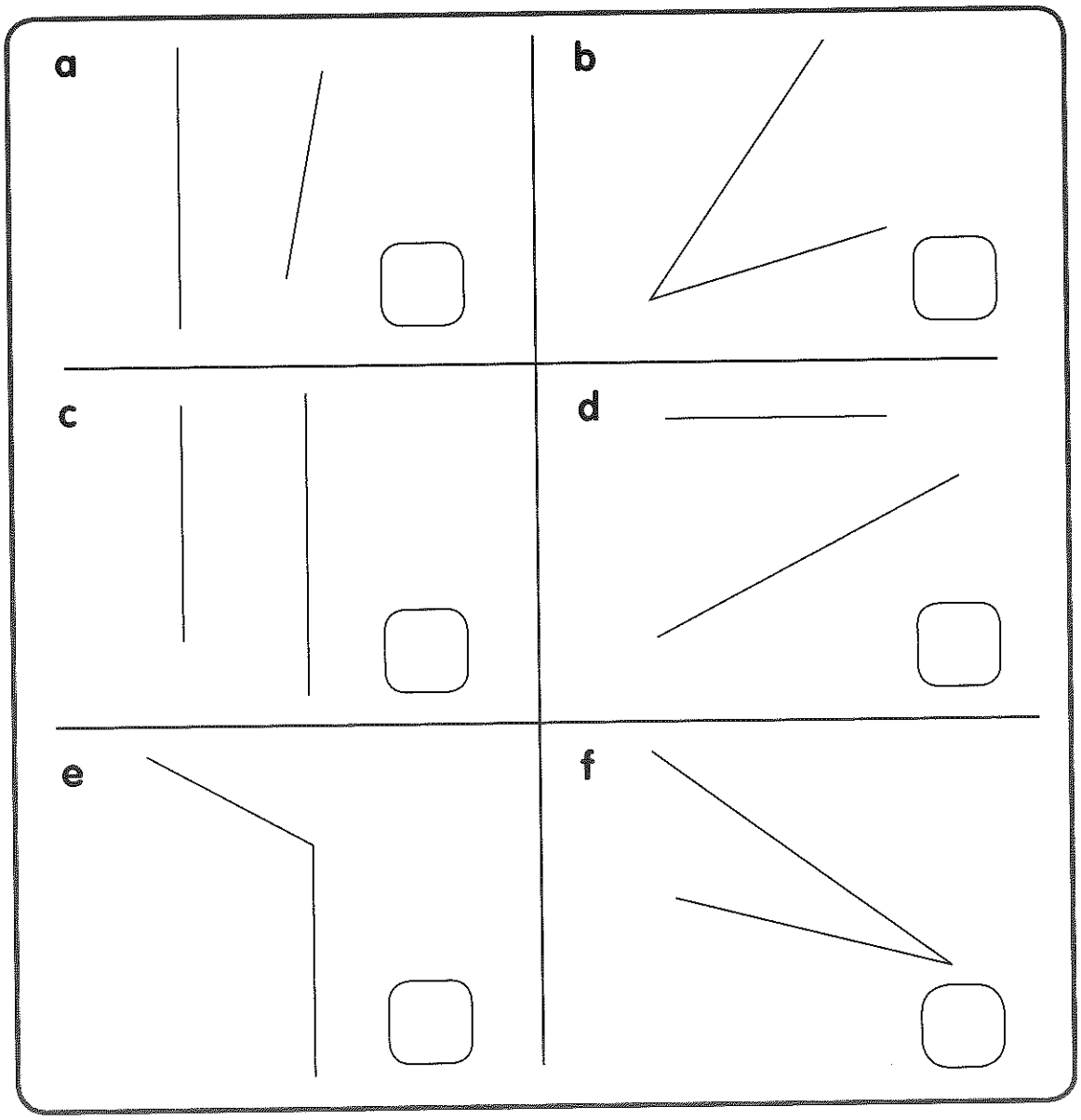

1 Put a tick (✓) in the box for the pairs of lines which make angles.

**2** Which angle is smaller? Put a tick (✓) in the box of the smaller angle.

**a**

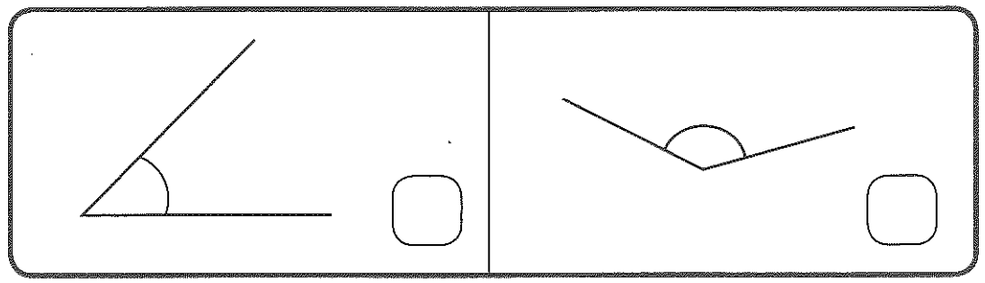

**b**

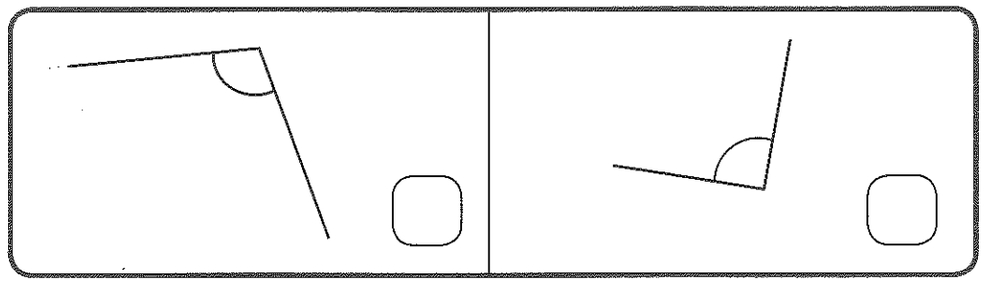

**3** Which angle is greater? Put a tick (✓) in the box of the greater angle.

**a**

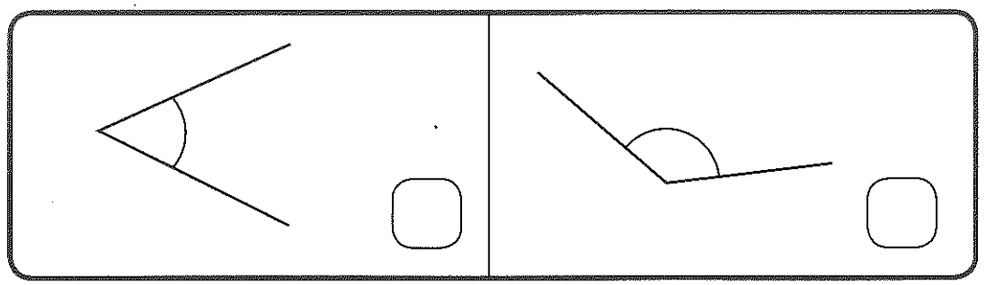

**b**

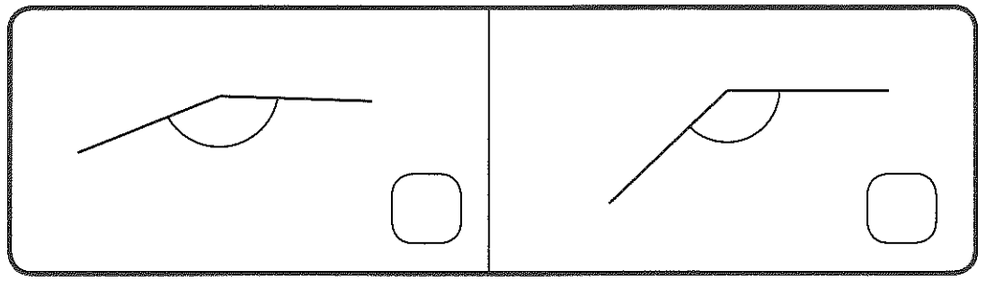



**4**

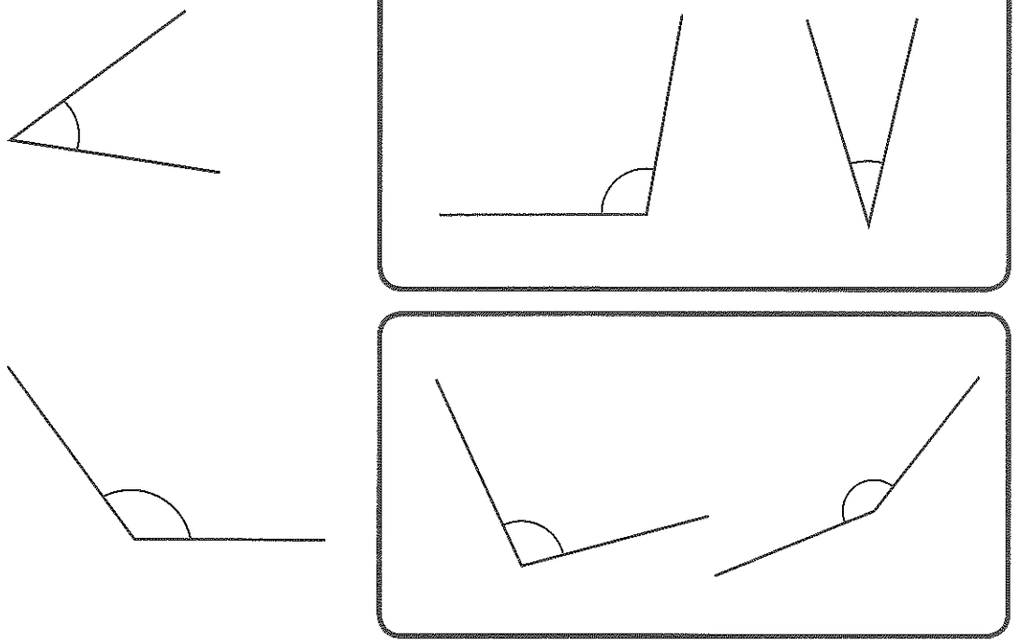

Circle the angle in each box that is greater than the angle shown on the left.

**5**

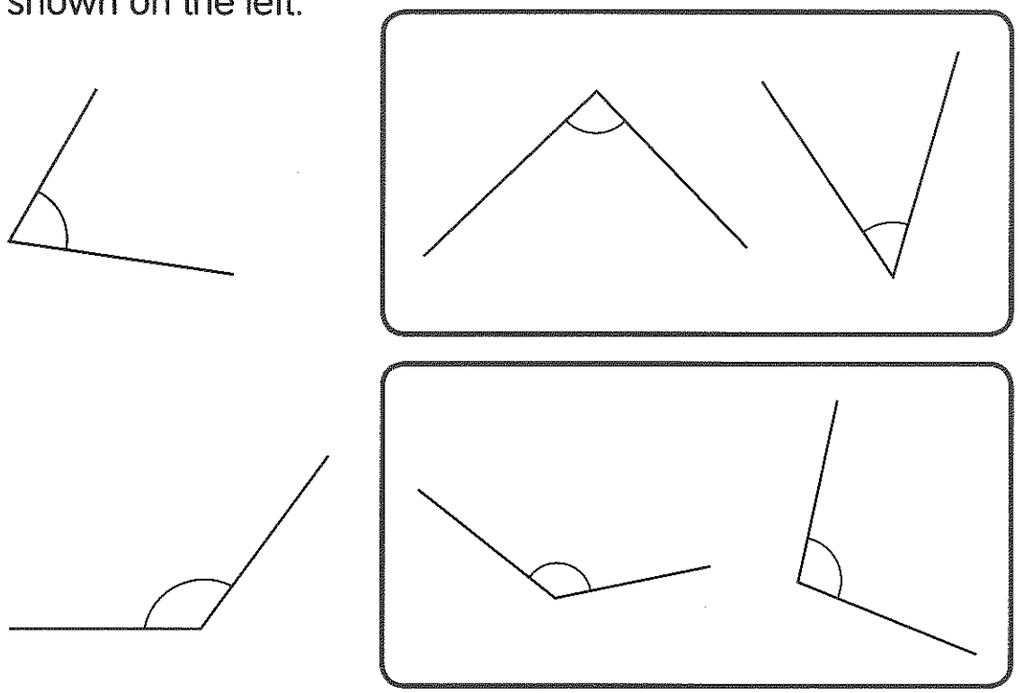

Circle the angle in each box that is smaller than the angle shown on the left.

**6**

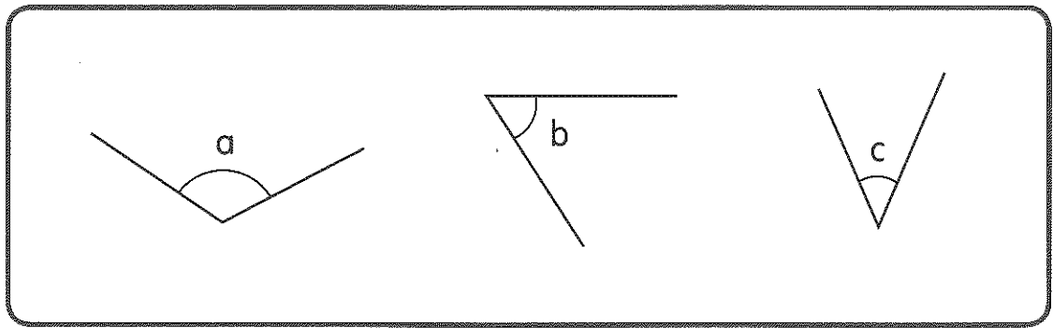

Look at these angles and fill in the spaces.

**a** Angle _____ is the smallest.

**b** Angle _____ is the greatest.

**c** Angle _____ is smaller than Angle b.

**7**

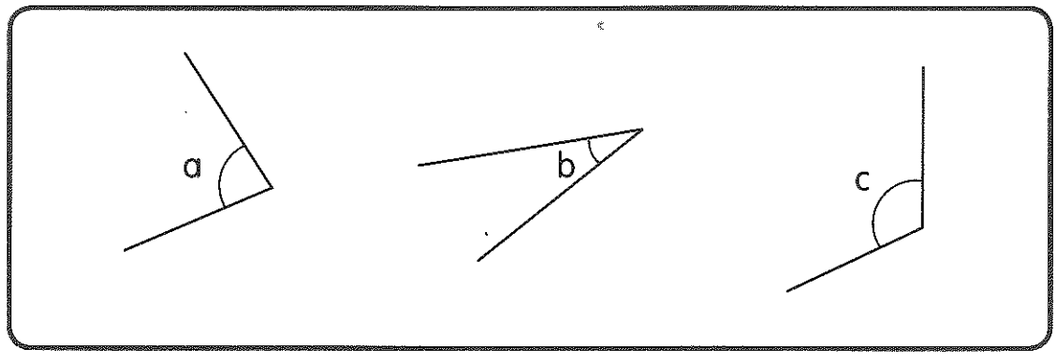

Arrange these angles in order of size, beginning with the greatest.

Angle _____, Angle _____, Angle _____

greatest



Date: _____

## Practice 2 Identifying angles

**1** Mark any two angles on each of the following objects.

**a**

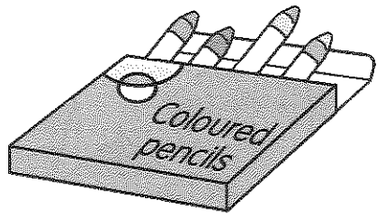


**b**

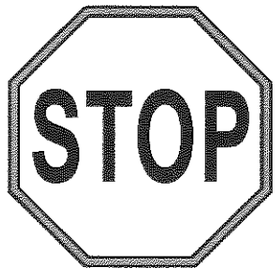


**c**

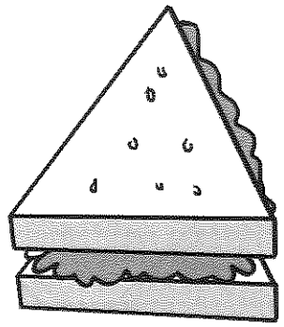

**d**

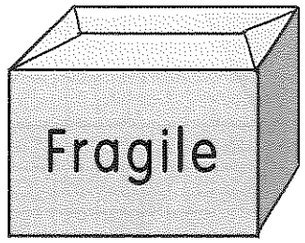


**e**

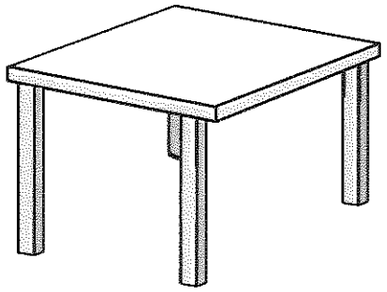

**f**

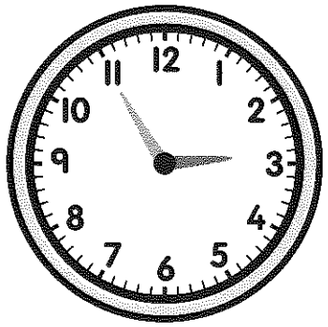

**2**

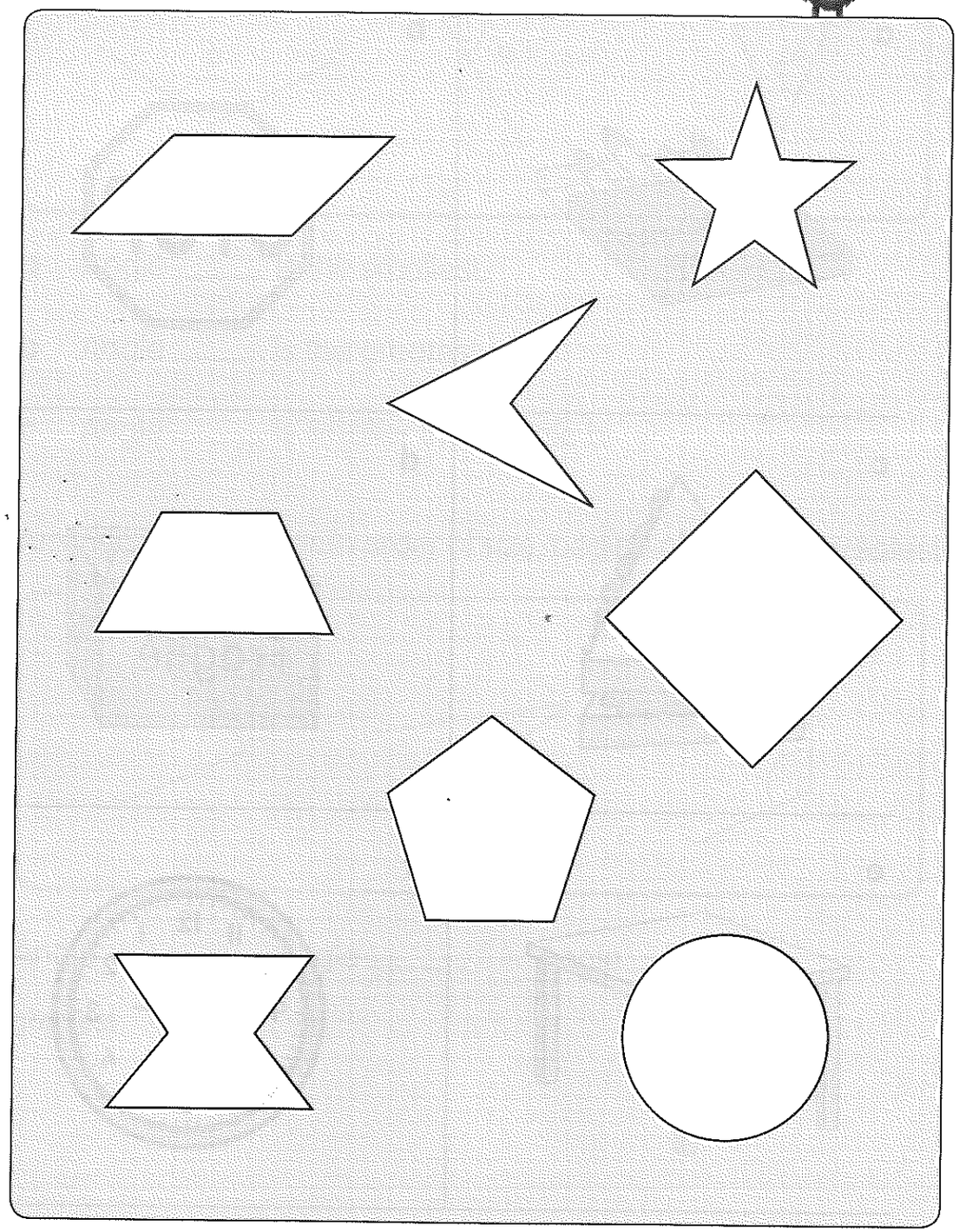

Mark two angles inside each of the following shapes.

**3** Peter draws the following shapes on dotty paper.
How many sides and angles does each shape have?
Mark all the angles inside each shape.

| Shape | Number of Sides | Number of Angles |
|---|---|---|
| 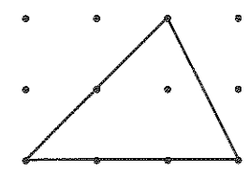 | | |
| 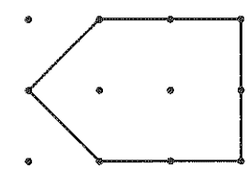 | | |
| 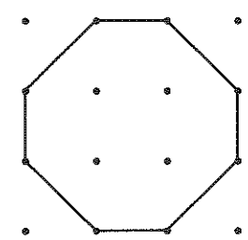 | | |
| 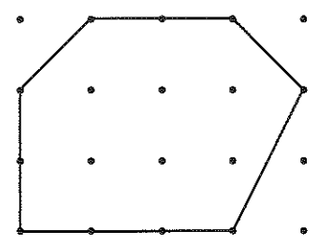 | | |
| 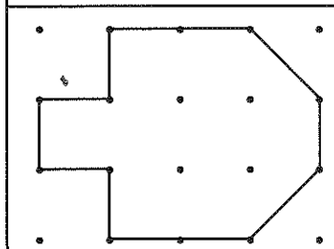 | | |

**4**

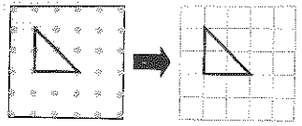

Make four different shapes on a geoboard. Draw each shape you have made onto a grid below. Write the number of sides and the number of angles inside each shape.

Example

**a**

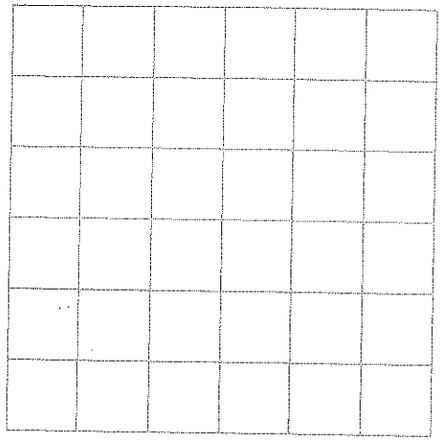

____ sides, ____ angles

**b**

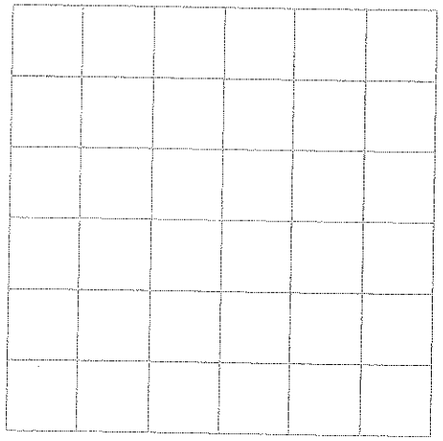

____ sides, ____ angles

**c**

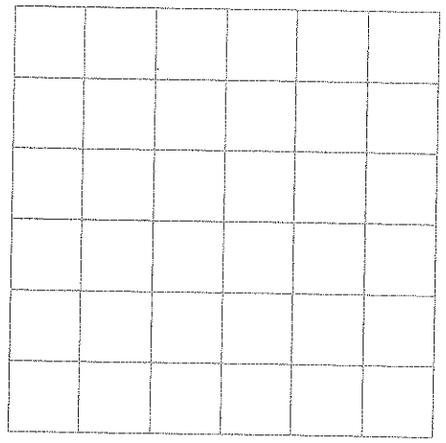

____ sides, ____ angles

**d**

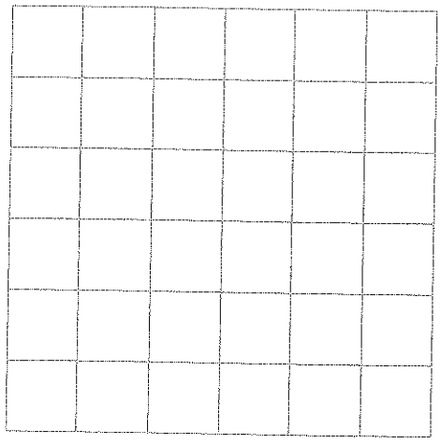

____ sides, ____ angles



Date: _____

## Practice 3 Right angles

**1**

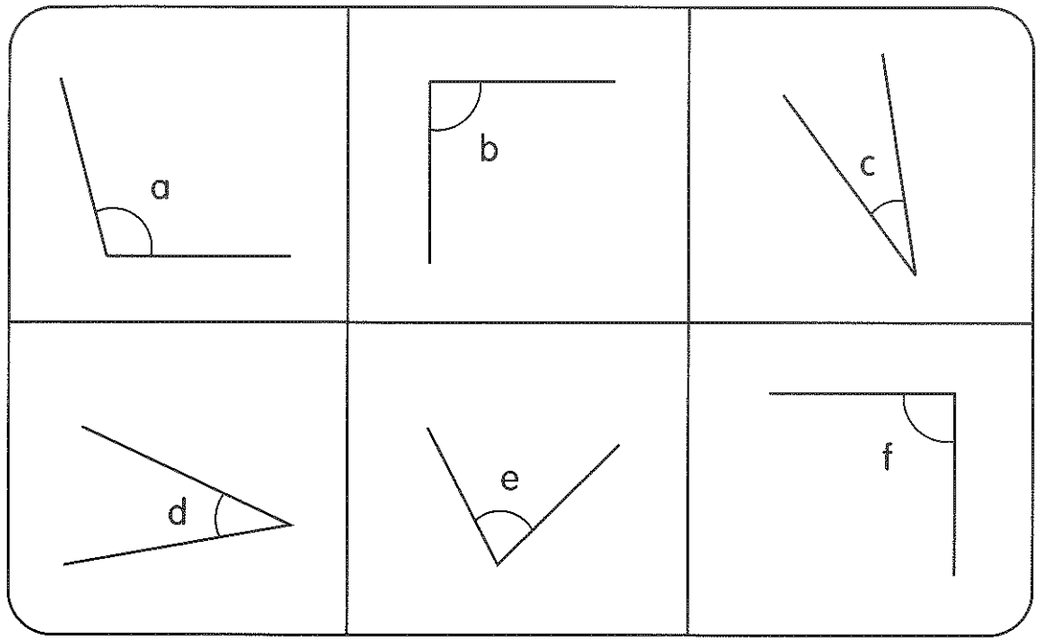

Look at these angles.
Use a piece of folded paper to help you answer the questions.

**a** Which of these angles are smaller than a right angle? _____

**b** Which of these angles are greater than a right angle? _____

**c** Which of these angles are right angles? _____

**2**

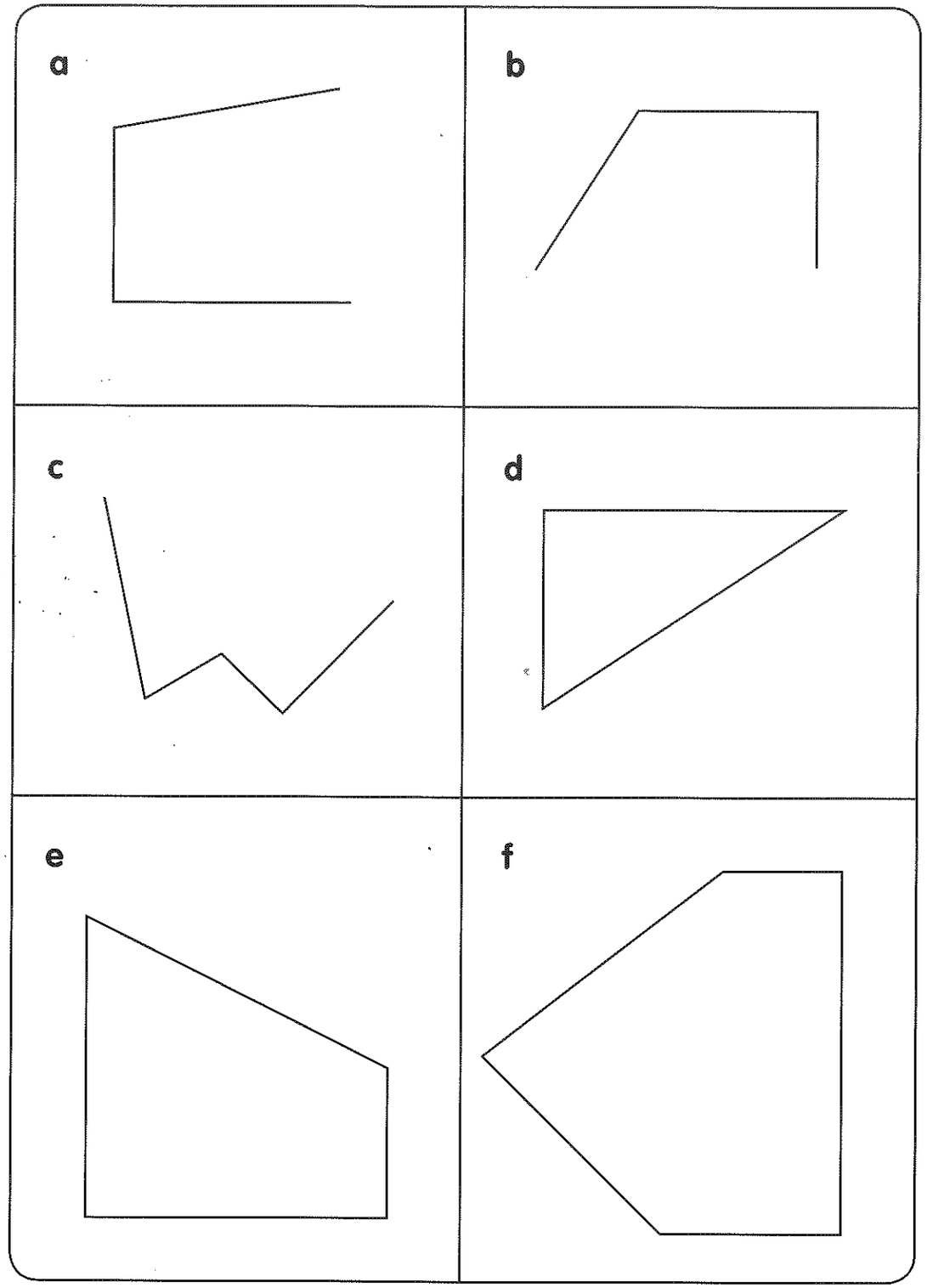

Mark all the right angles in each of the following.

Date: _____

## Challenging Practice

**1** Draw the following on the dotty paper below.

**a** A shape with 5 sides and 5 angles.

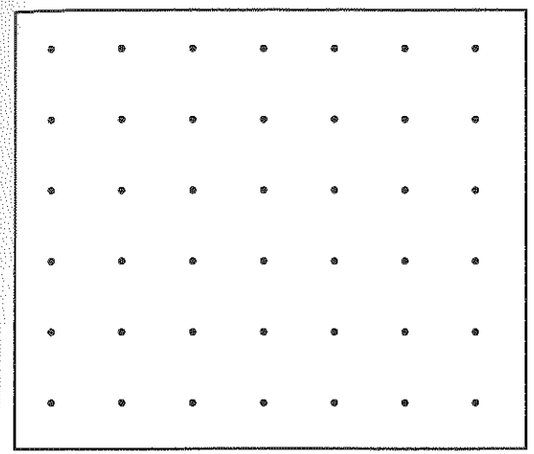

**b** A shape with 3 sides and 2 angles smaller than a right angle.

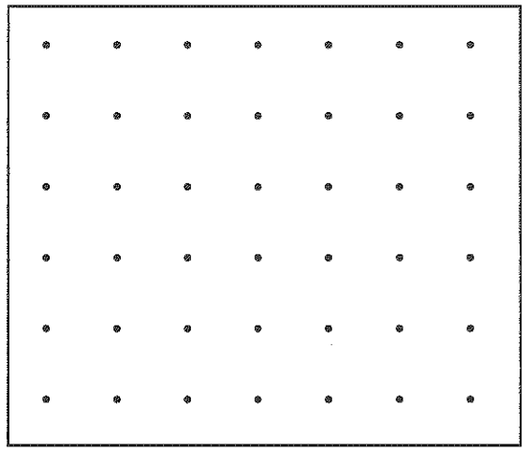

**c** A shape with 4 sides and an angle greater than a right angle.

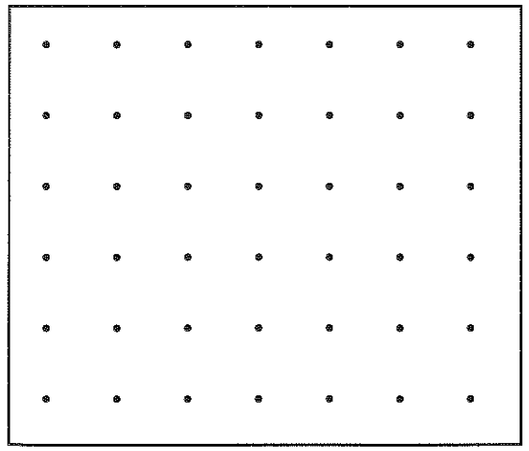

**d** A shape with 7 sides and 7 angles, 3 of which are right angles.

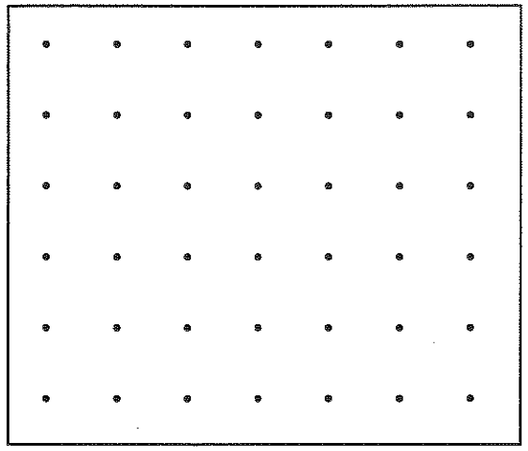

Date: _____

# Problem Solving

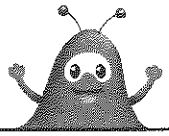

1 On the dotty paper below, draw a triangle with a right angle.

Can you draw a triangle with 2 right angles? _____

2 On the dotty paper below, draw a shape with 4 sides and 2 right angles.

What do you notice about the other angles in the shape?

_____